Find trace points of the straight line m

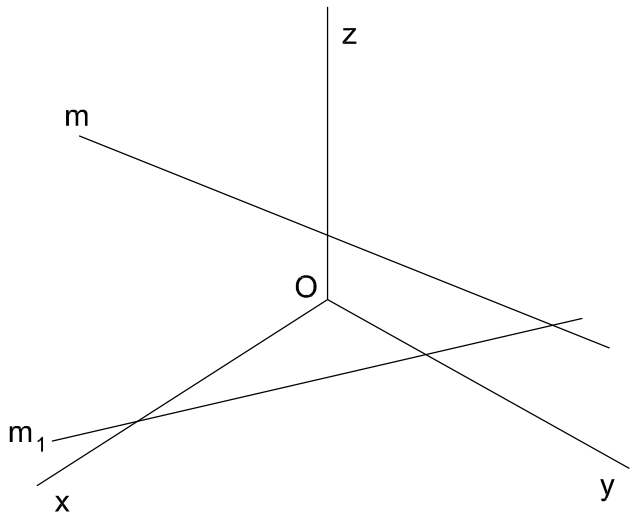

Find the axonometric projection of the straight line m lying in the plane σ.

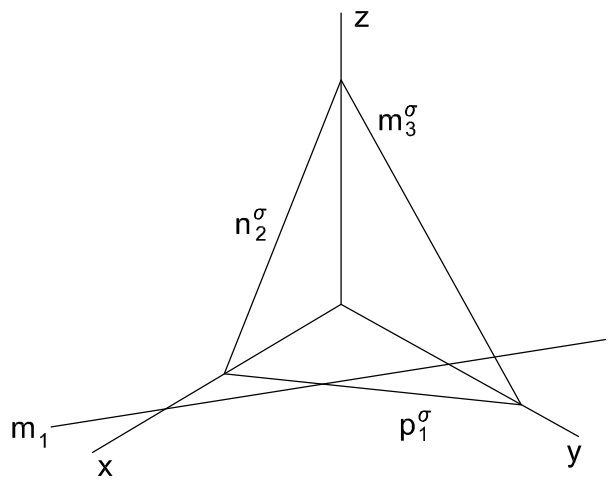

Find traces of the plane ABC.

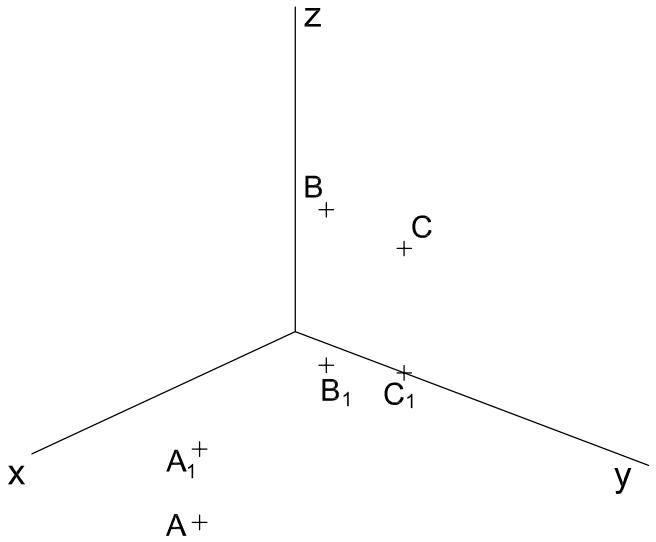

Construct the intersection of the straight line a with the parallelogram ABCD. Highlight the visibility of the line a.

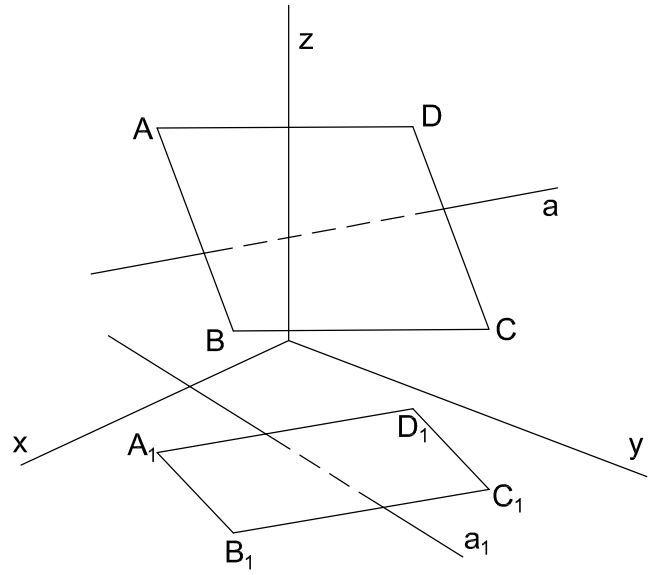

Find the intersection of the straight line with the plane.

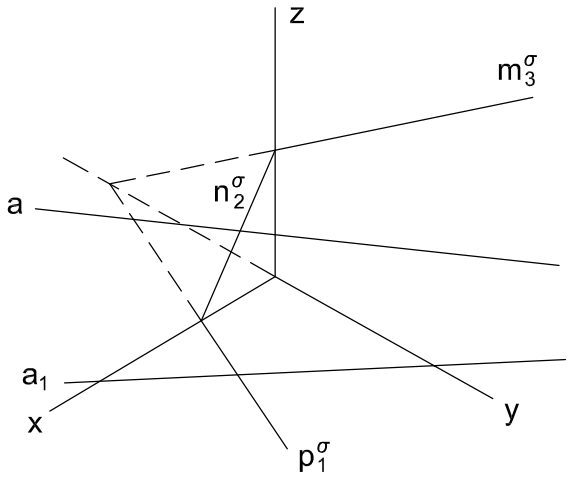

Construct the intersection of given planes.

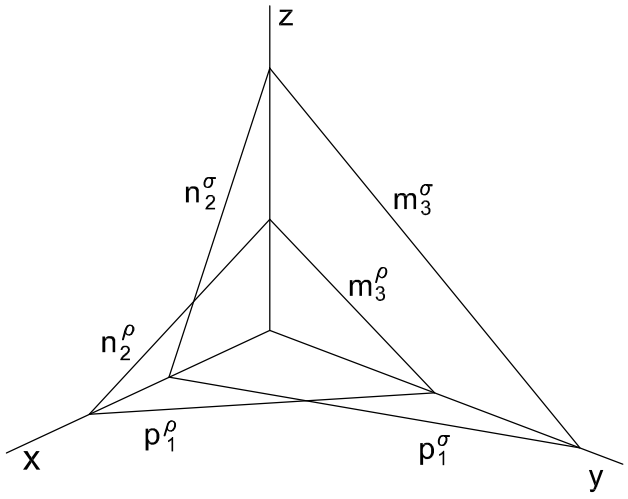